The BIG Game

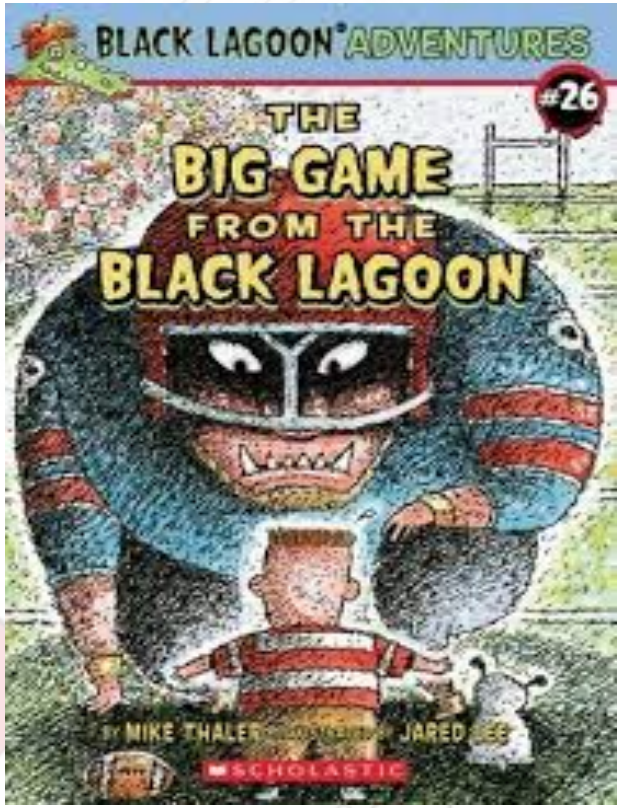

This booklet belongs to : _____

Chapters ❶ to ❸

1. What is the challenge about ? _____

2. Who will Hubbie play against ? _____

3.

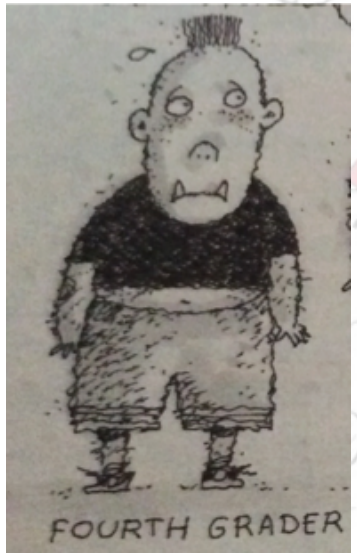

Describe his opponents. Write 3 adjectives :

-_____ -_____

-_____

4. Who is Hubbie's coach ? _____

5.

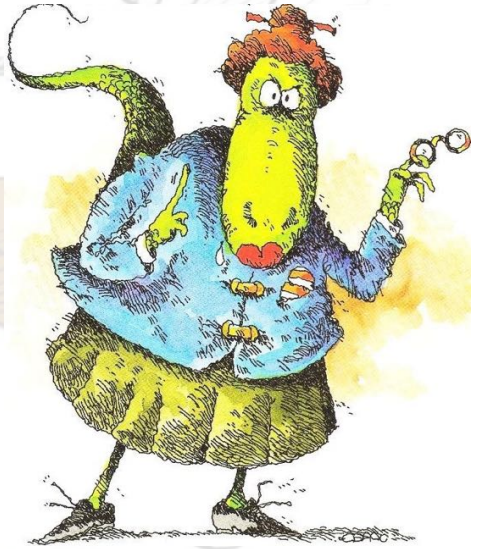

What is the name of Hubbie's football team ? _____
   Invent a logo for their new football team name.

6. If **YOU** would have to invent a football team name, what would it be ? Write the name and draw the logo you would like to have. Follow the instructions down here.

Sports Jersey Glyph

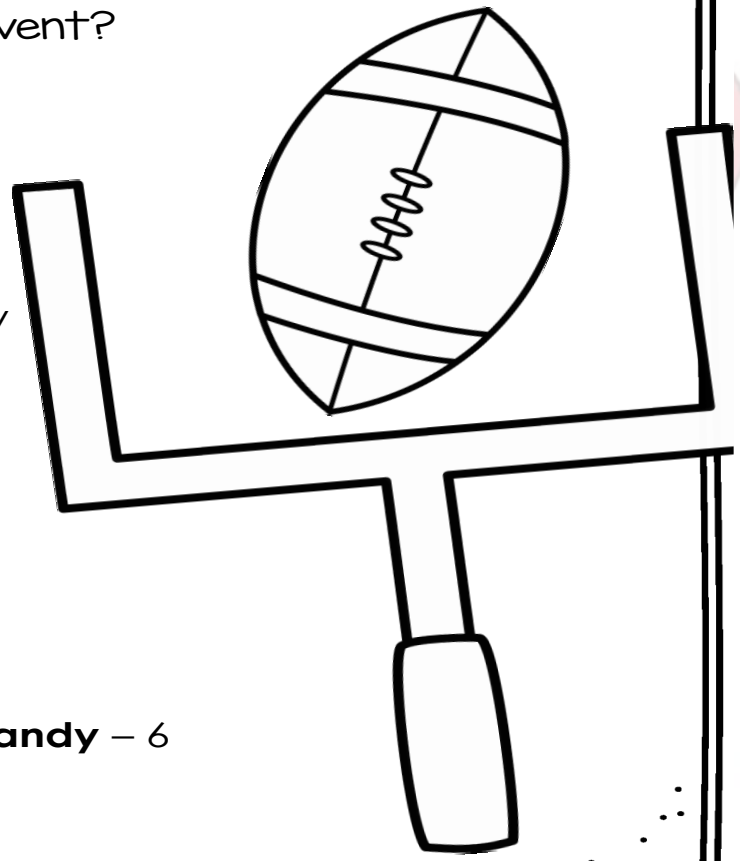

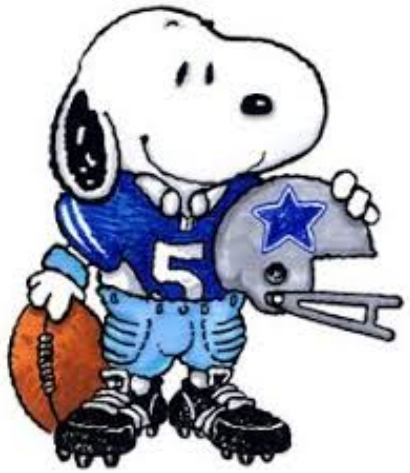

Jersey Style

Would you rather watch sports on TV or go to the event?

- **watch on TV** – round neck jersey
- **go to event** – v-neck jersey

Jersey Color

What is your favorite sport?

- **football** – green
- **baseball** – blue
- **soccer** – red
- **basketball** –yellow

Sleeve Stripes

Do you play on a sports team?

- **yes** – two stripes on each sleeve
- **no** – one stripe on each sleeve

Jersey Number

What is your favorite snack to have during a game?

- **popcorn** – 1
- **hotdog** – 4
- **nachos** – 2
- **peanuts** – 5
- **pizza** – 3
- **cotton candy** – 6

Write your name on your jersey.

© 2007-2018 Teacher's Clubhouse, Inc.

Jersey Glyph Scavenger Hunt

Look at your classmates' jersey glyphs. Use their glyphs to complete this scavenger hunt. Try to fill as many boxes as quickly as you can.

...likes to watch sports on TV	...likes basketball best	...does not play on a sports team	...likes to eat nachos during the game
...likes baseball best	...likes to eat hotdogs during games	...likes to go to sporting events	...plays on a sports team
...likes to eat pizza during the game	...likes soccer the best	...likes to eat cotton candy during the game	...likes football the best

CHALLENGE QUESTIONS:

How many people like to eat popcorn or peanuts during the game? _____ What is the favorite sport of most of your classmates? _____ Do more people play on a sports team or not play on a sports team? _____

© 2007-2018 Teacher's Clubhouse, Inc.

7. In chapter 3, they described the positions in a football game. What are the positions ?

_____ _____

_____ _____

_____ _____

8. Circle the 2 positions that mean the same.

9.

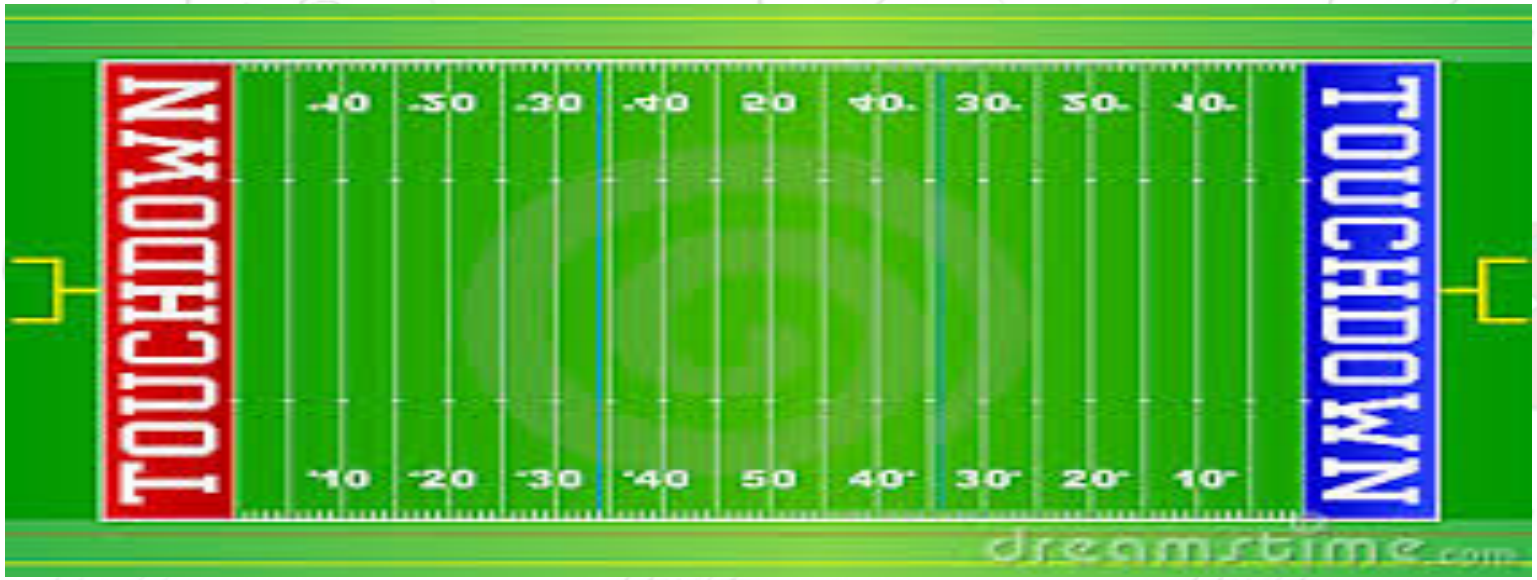

Draw the positions on a football field.

Chapter 4

10. What snack did Hubbie eat ? _____

11. What kind of snack would you like to eat ? Create the halftime snack.

Name: _____

The Ultimate Halftime Snack

You're in charge of making the halftime snack for your football party. You're only allowed to make one snack, so choose wisely! You may even want to combine a couple of your favorite snacks! Love tater tots and nachos…make TOTCHOS! Have fun and be creative. Make a snack everyone will love!

Snack Name:

Ingredients:

_____ _____

_____ _____

_____ _____

_____ _____

Directions:

_____

_____

_____

_____

_____

_____

_____

_____

© 2007-2018 Teacher's Clubhouse, Inc.

Chapter ❺

12. In his dream, Hubbie was playing every position. What position would you like to be at ? _____

Why ? (Write down qualities you have to attempt this position).

_____

_____

_____

_____

13.

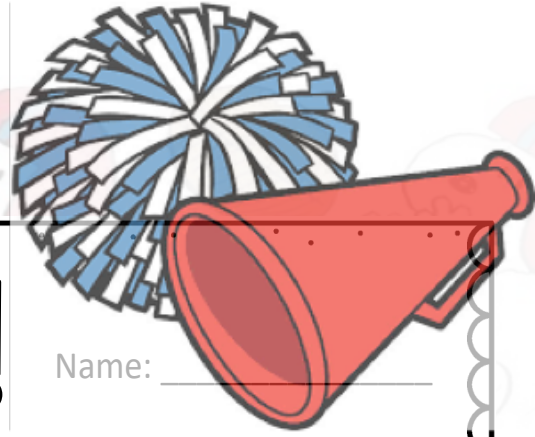

A cheer is to give a loud shout of encouragement as :

Go Devils!
De-vils just can't be beat,
De-vils make you feel the heat!
Goooo Devils!

B-E-S-T!
Give me a B! Give me an E!
Give me an S! Give me a T!
What's that spell? Best! Best!
Put us to the test!
We'll beat the Hornets!
We won't give 'em a rest!

Invent one for Hubbie's team.

Go Team, Go!

Name: _____

You may use scratch paper to work on your cheer. Use the checklist below to make sure your cheer has all of the required parts. Write your final cheer on this page to share with the class.

- ❑ 4 lines
- ❑ 2 rhyming lines
- ❑ 4 verbs
- ❑ 2 adjectives
- ❑ pattern
- ❑ rhythm

_____
_____
_____
_____
_____
_____
_____
_____

© 2007-2018 Teacher's Clubhouse, Inc.

Chapter ❼ to ❾

14. It's your turn now. Let's try out!

PAPER FOOTBALL BOWL XIV

You will challenge a partner in a paper football challenge. After creating paper footballs, you will each have three attempts at "thumping" your football to see how far you can make it go. After each thump, you will measure the distance and record it on the chart below. Use these distances to answer the questions that follow.

Unit Used to Measure: _____

inches, centimeters, feet, cubes, pennies, etc.

	Player 1	Player 2
Name:		
Attempt 1:		
Attempt 2:		
Attempt 3:		

Use the back of your paper to write addition and subtraction sentences to help you answer the following questions.

1. Which player had the farthest attempt? _____
2. What was the longest distance a football traveled? _____
3. What was the shortest distance a football traveled? _____
4. What was the difference between the longest and shortest difference? _____
5. What was the difference between the players' longest distances? _____
6. Add up the distances for all attempts for each player to find their **totals**. What were the total distances for each player?

Player 1: _____ Player 2: _____

© 2007-2018 Teacher's Clubhouse, Inc.

Game Day !!!

For this important day, spectators are welcome, ... but they need their ticket. Follow the instructions to create Cool Cats game ticket.

Ticket Designer

- The gate number must be an even number that is a multiple of three.
- The section number must be a two-digit number that is odd.
- The row number must be a two-digit number whose digits equal a sum of 12.
- The seat number must be a three-digit number whose tens digit is two more than the ones digit.
- The date must include the month, day, and year (for this year's game).
- The time must include AM or PM.
- The price must be an odd three-digit number between 200 and 300.
- The game number must be written in Roman Numerals.
- The host city's name should be included in the design, which should represent the city somehow.

© 2007-2018 Teacher's Clubhouse, Inc.

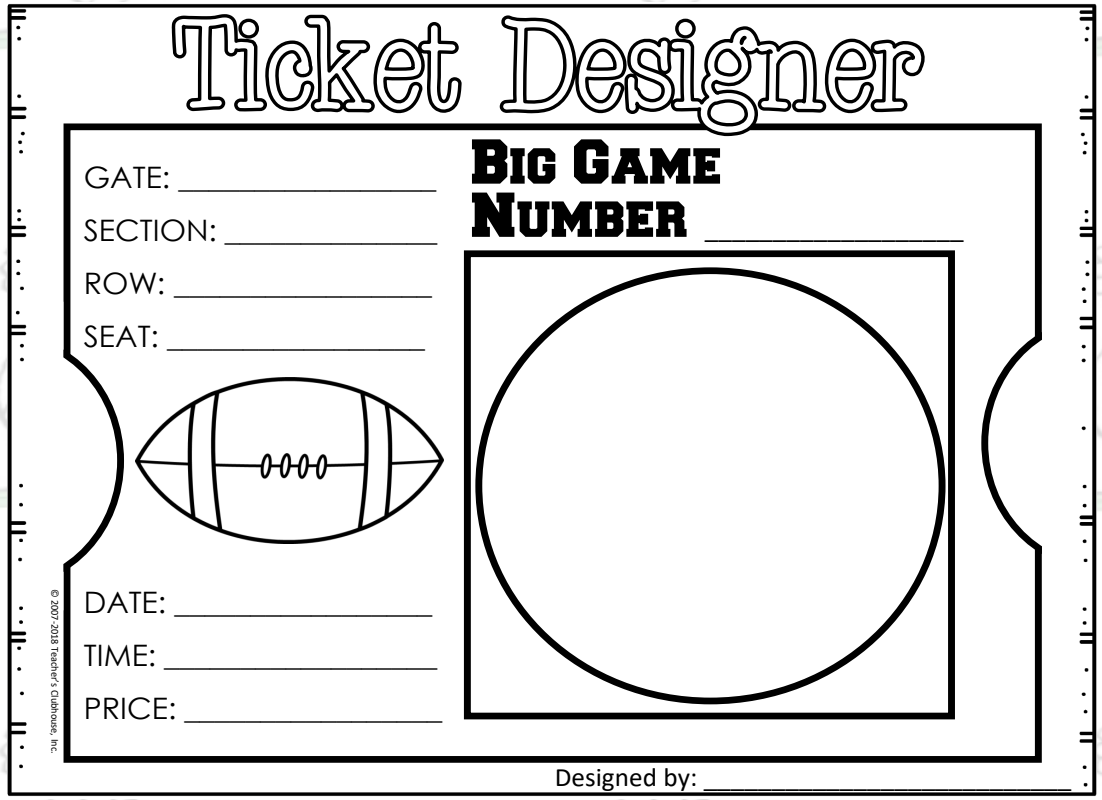

❶❺.Which team do you think will win ? _____

Chapter 12 CELEBRATION AND AWARDS!

16. At the end of the game, who got an award ? Write the name of the player and the award he/she received. Then, write down the name of a student in your class who could deserve this award.

Player	Award	Student (from your class)
_____	_____	_____
_____	_____	_____
_____	_____	_____
_____	_____	_____

17. Create a new award for a player in the book. _____

18.

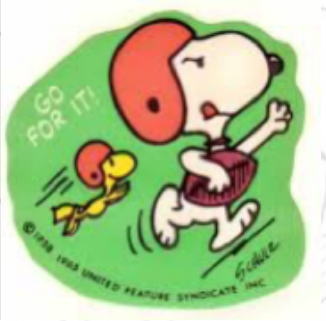

What kind of award would YOU receive? _____